Subtraction Activity 2

Maximum Expected Time Completion: 15 minutes

Subtraction Fun with Shapes

1. 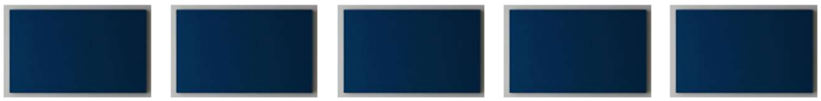

Take away 3.

How many blue rectangles are left? _____

2. 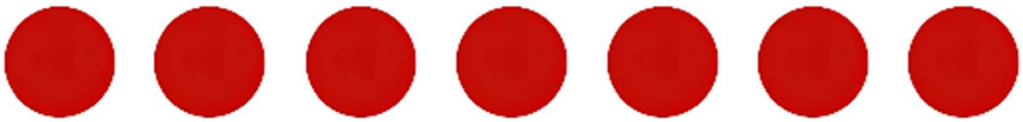

Take away 5.

How many red circles are left? _____

3. 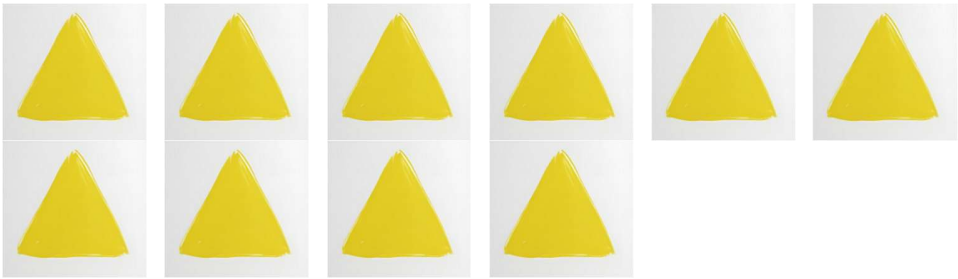

Take away 8.

How many yellow triangles are left? _____

Disclaimer:
This worksheet is distributed for free and is not intended to measure a child's skills or intelligence. It is designed as a supplementary exercise to support the child's learning alongside the educational activities they receive from schools or other institutions.

4. 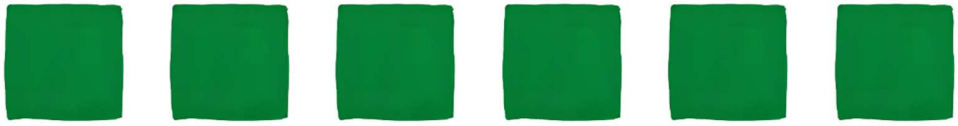

Take away 4.
How many green squares are left? _____

5. 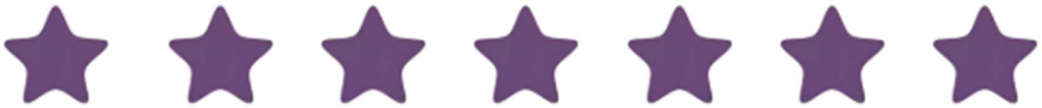

Take away 5.
How many violet stars are left? _____

6. 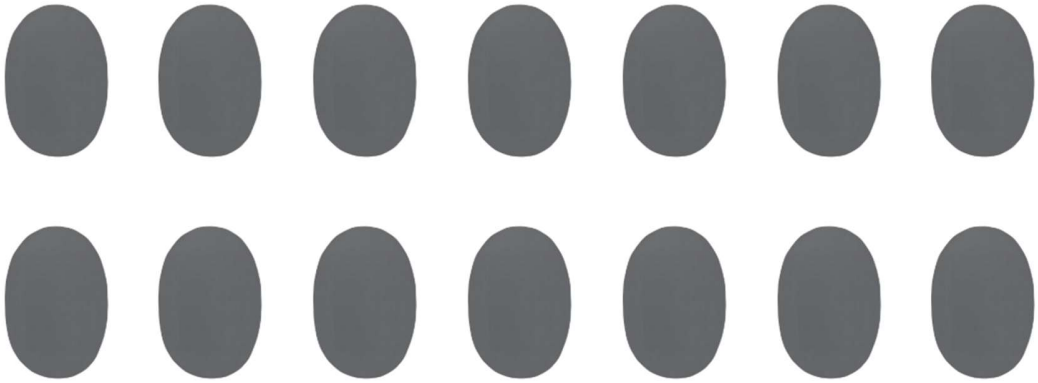

Take away 12.
How many gray ovals are left? _____

Disclaimer:
This worksheet is distributed for free and is not intended to measure a child's skills or intelligence. It is designed as a supplementary exercise to support the child's learning alongside the educational activities they receive from schools or other institutions.

7. 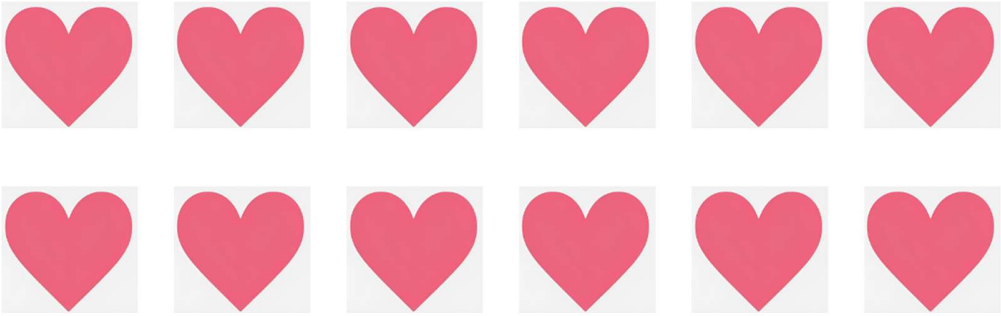

Take away 10.
How many pink hearts are left? _____

8. 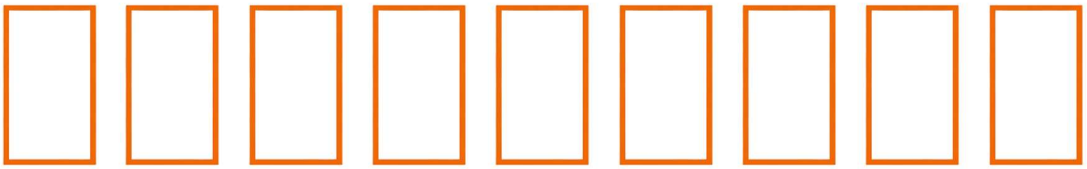

Take away 9.
How many orange rectangles are left? _____

9. 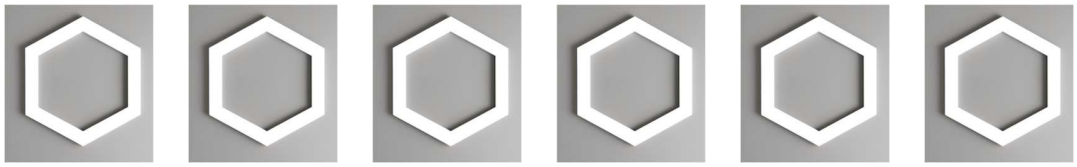

Take away 4.
How many hexagons are left? _____

Disclaimer:
This worksheet is distributed for free and is not intended to measure a child's skills or intelligence. It is designed as a supplementary exercise to support the child's learning alongside the educational activities they receive from schools or other institutions.

10.

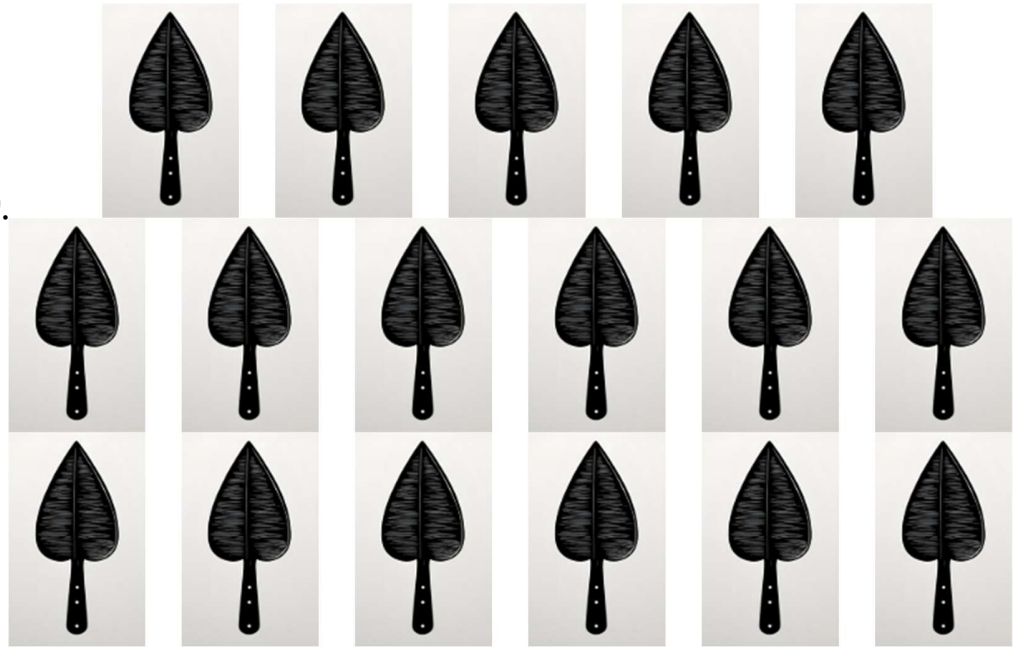

Take away 15.

How many spades are left? _____

Disclaimer:
This worksheet is distributed for free and is not intended to measure a child's skills or intelligence. It is designed as a supplementary exercise to support the child's learning alongside the educational activities they receive from schools or other institutions.